Find the area of each triangle worksheet 5

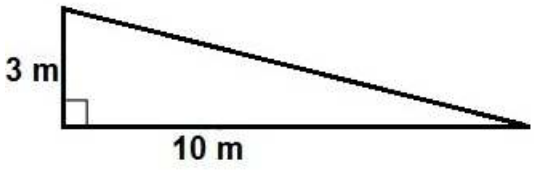

Area=_____

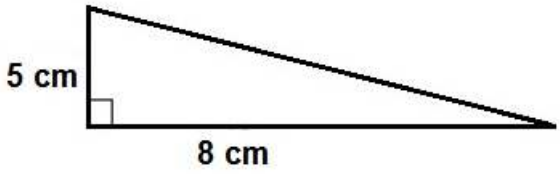

Area_____

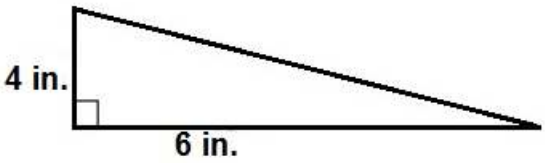

Area_____

$$A = \frac{1}{2} \times (base \times height)$$

A is the area, b is the length of the base, h is the height.

Find the area of each triangle

worksheet 5 answers

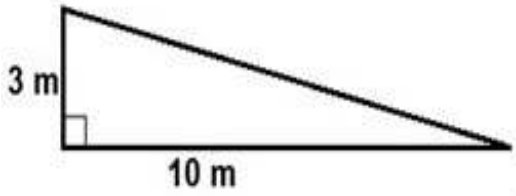

Area= 15 m^2

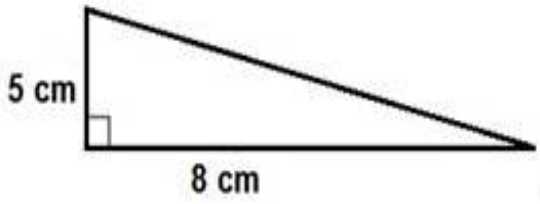

Area 20 cm^2

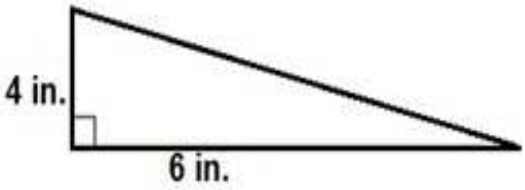

Area 12 $inch^2$