Find the volume of each cylinder

worksheet 2

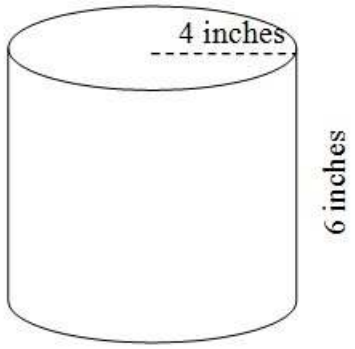

V = _____

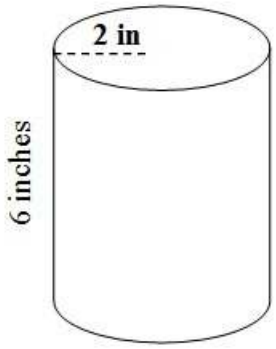

V _____

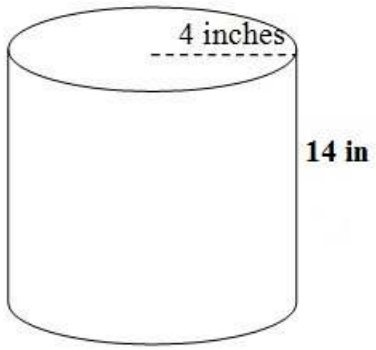

V = _____

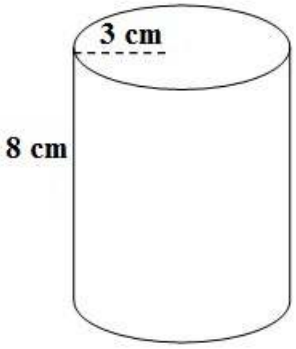

V = _____

Find the volume of each cylinder

worksheet 2 answers

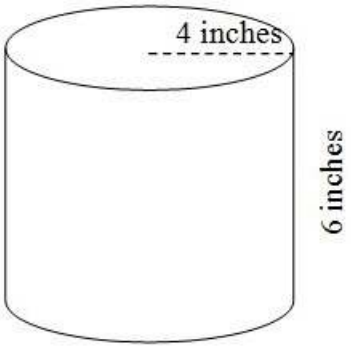

V = **301.44 cubic inches**

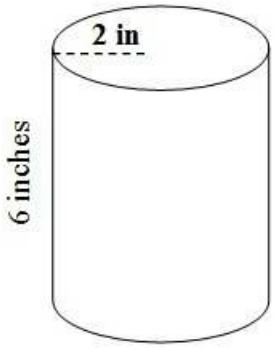

V **75.36 in^3**

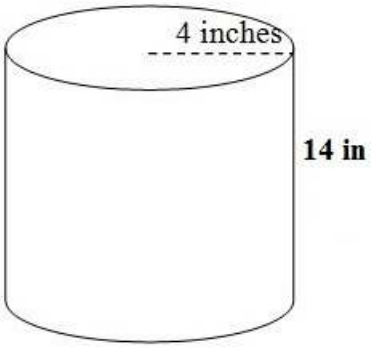

V = **703.36 cubic inches**

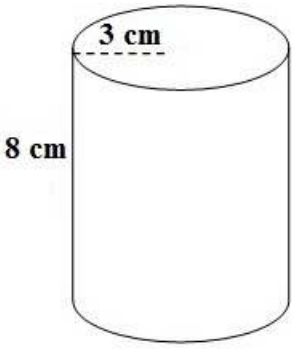

V = **226.08 cm^3**